Army Public School
Preschool sector G-DHA II
Islamabad

Class:Prep

MATH

Summer Task 2020

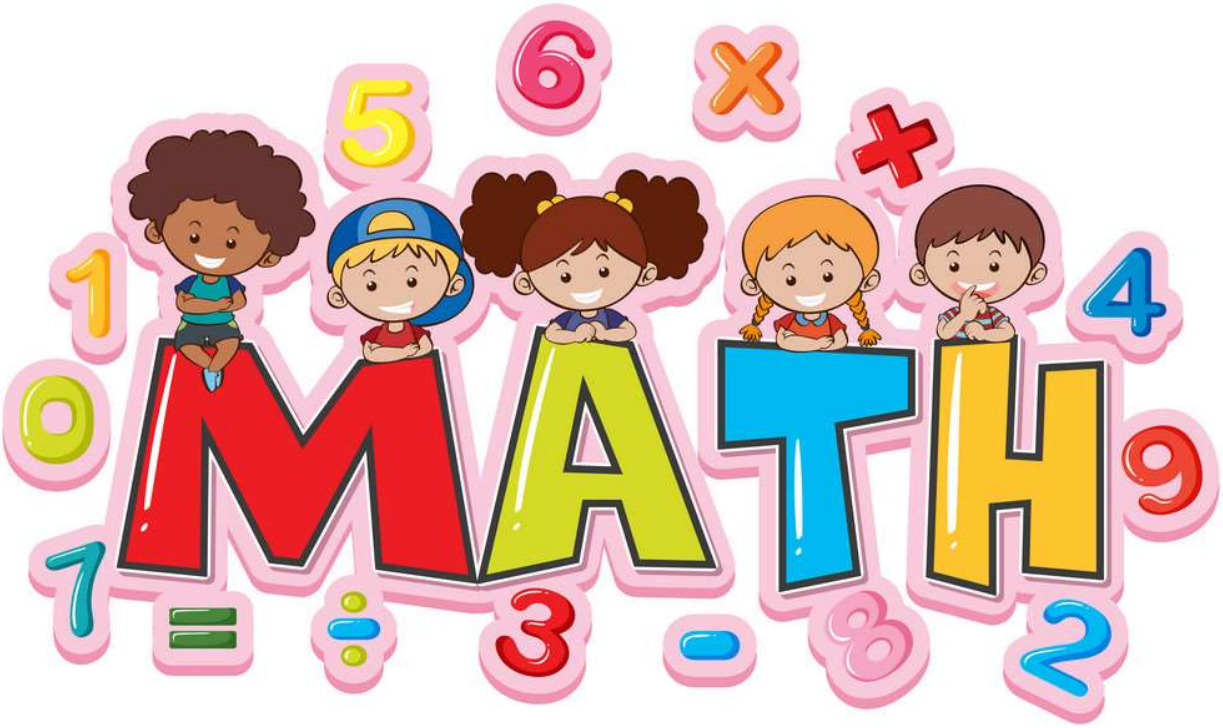

Student Name:

Section:

Army Public School
Preschool sector G-DHA II
Islamabad

Class:Prep

WEEK 1

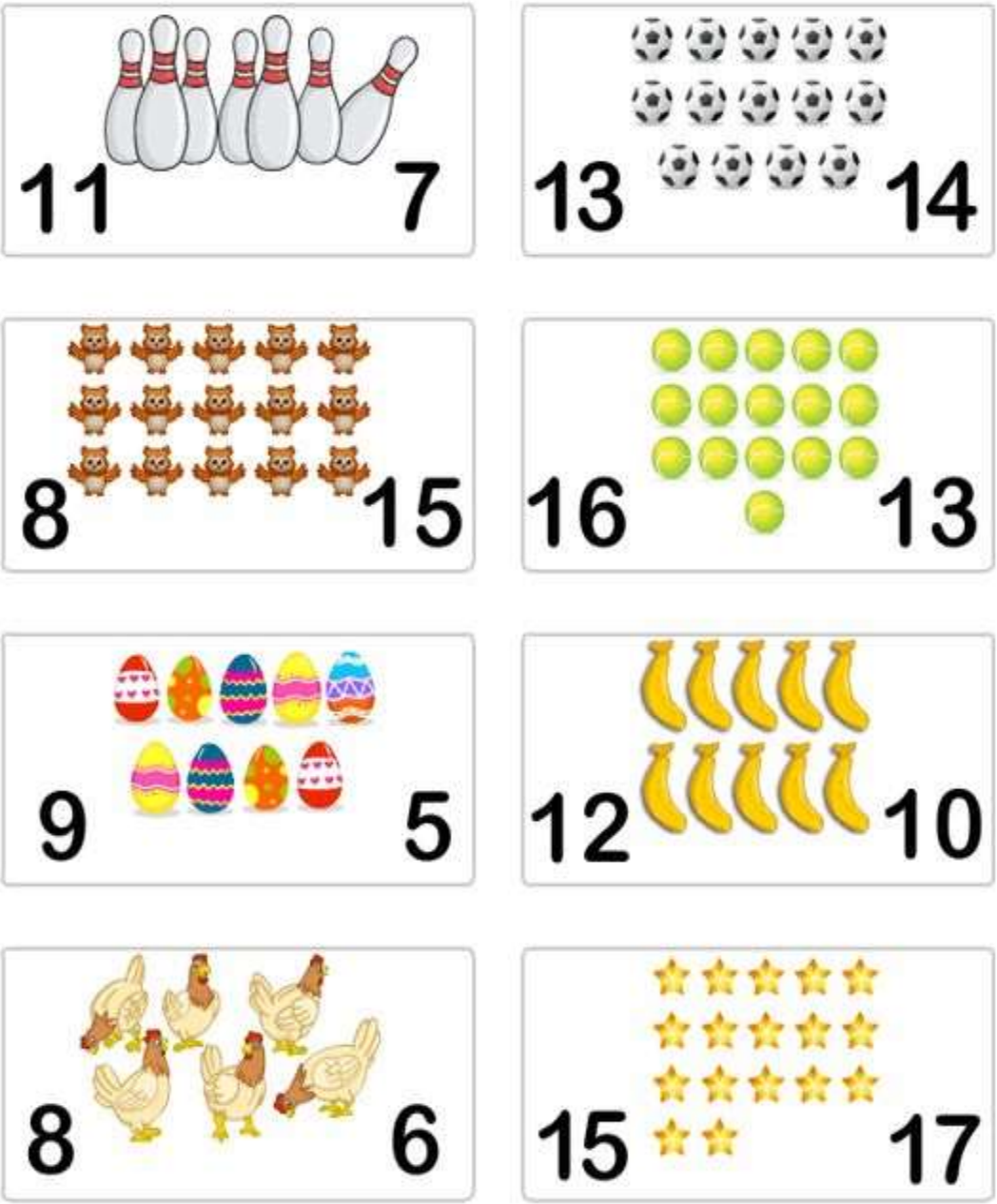

Count the pictures and circle the correct number.

Army Public School
Preschool sector G-DHA II
Islamabad

Class:Prep

WEEK 2

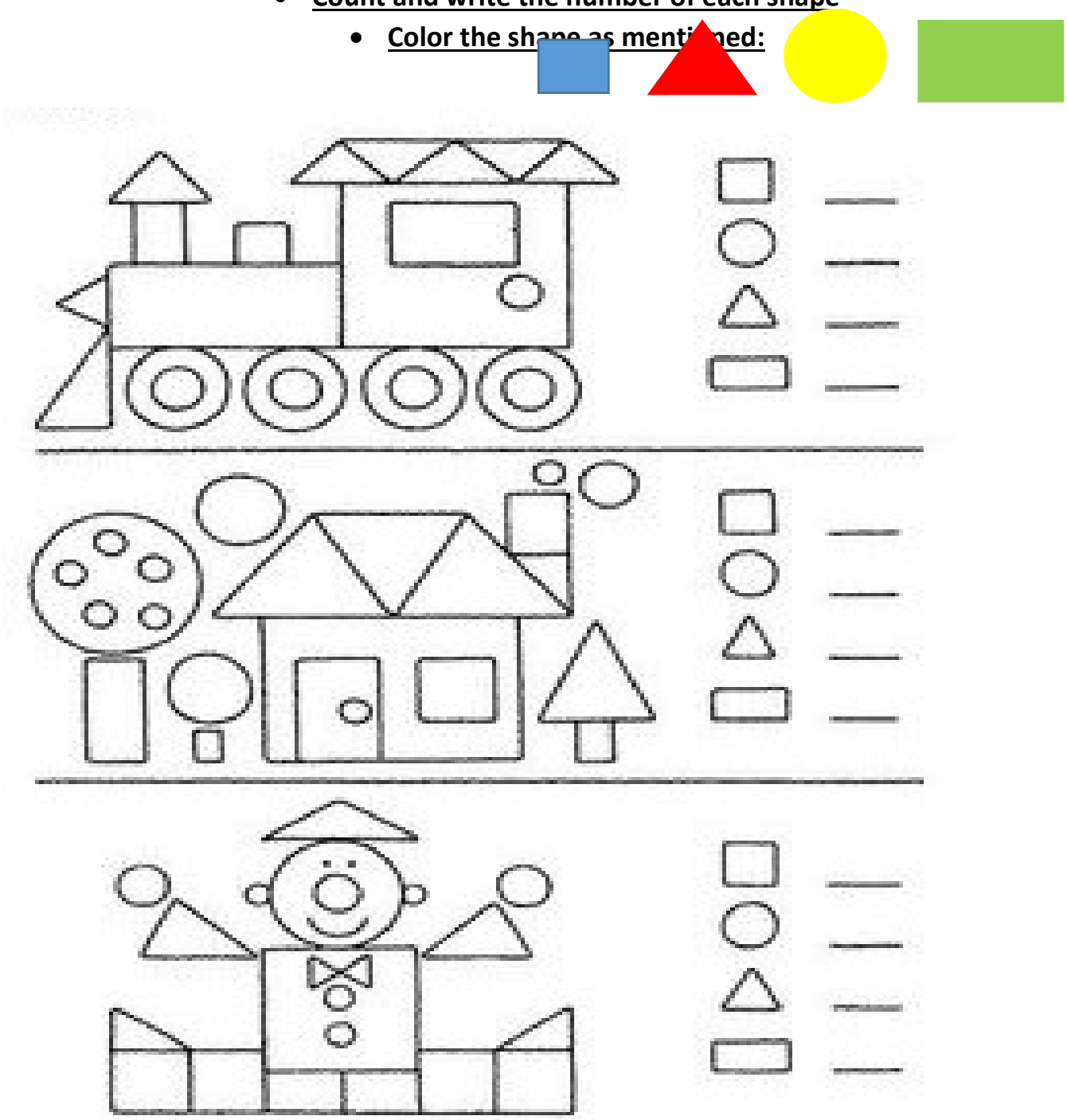

- **Count and write the number of each shape**
- **Color the shape as mentioned:**

Army Public School
Preschool sector G-DHA II
Islamabad

Class:Prep

WEEK 3

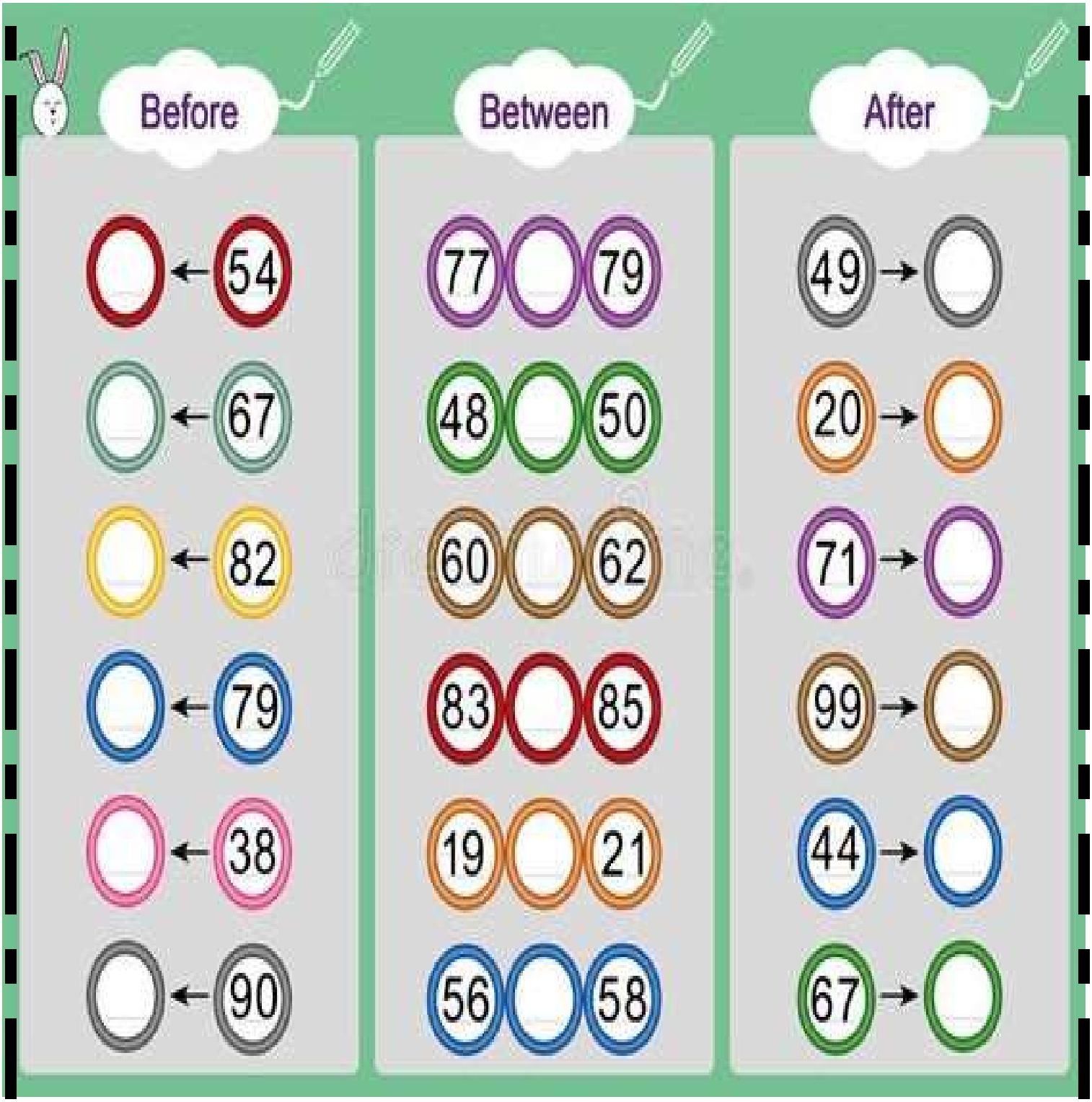

Army Public School
Preschool sector G-DHA II
Islamabad

Class:Prep

WEEK 3

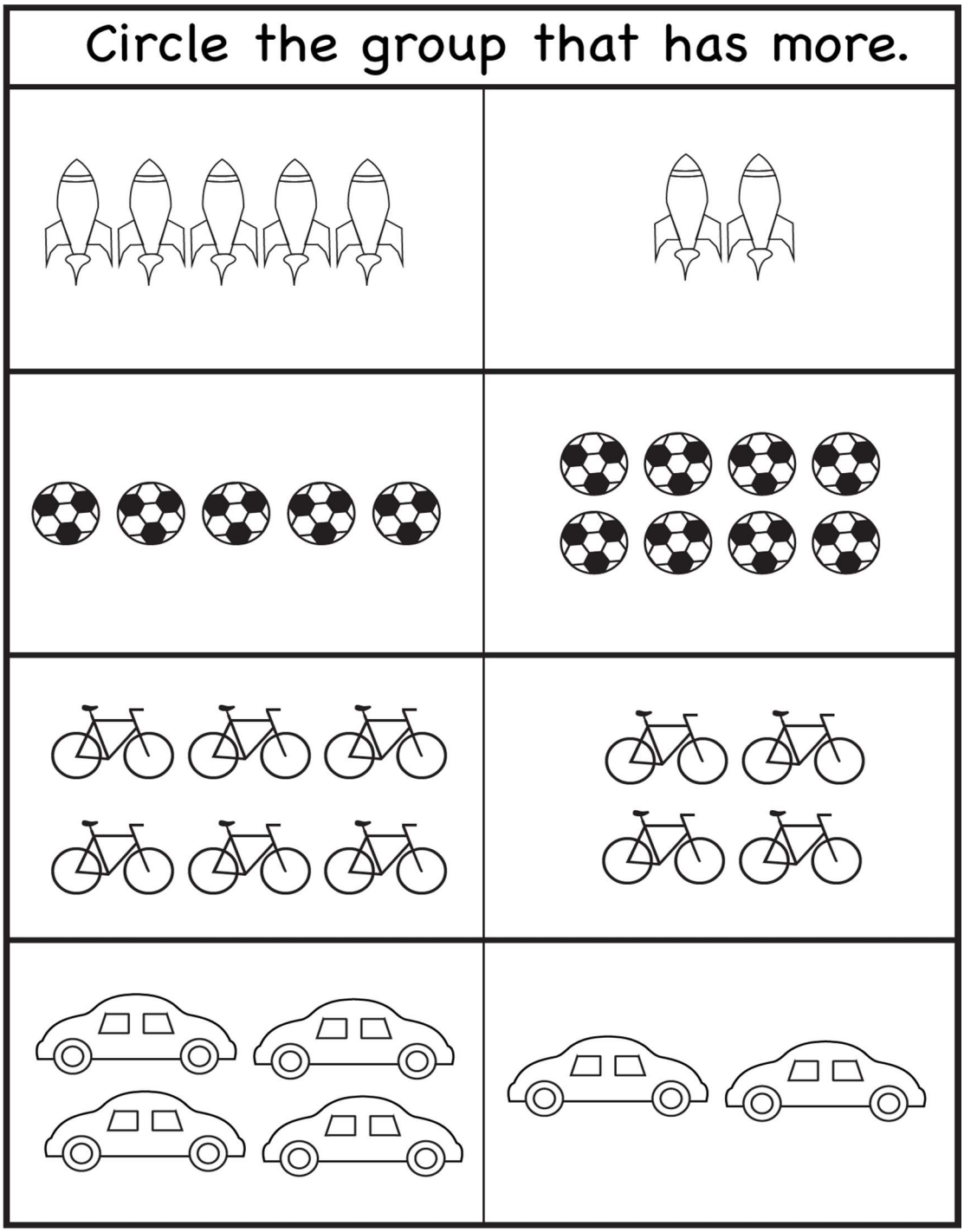

Army Public School
Preschool sector G-DHA II
Islamabad

Class:Prep

WEEK 2

More or less

(Age

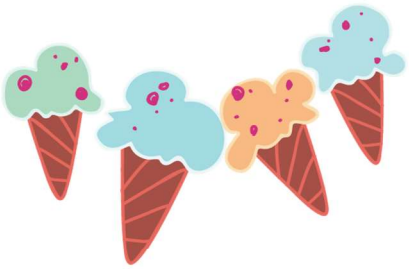

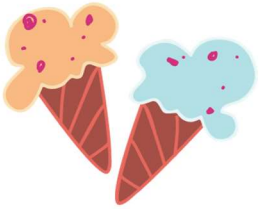

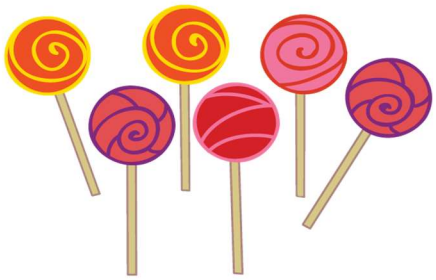

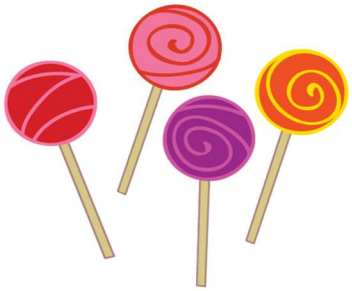

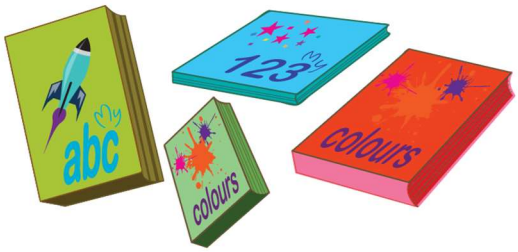

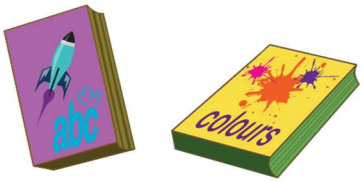

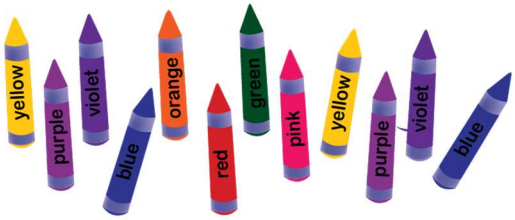

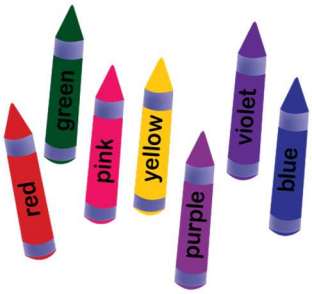

Count the number of objects and circle the lowest group.

Army Public School
Preschool sector G-DHA II
Islamabad

Class:Prep

WEEK 2

Greater Than - Numbers

Circle the number in each set that is greater.

5	3	9	5
4	7	3	6
8	10	2	7
1	2	8	4

Army Public School
Preschool sector G-DHA II
Islamabad

Class:Prep

WEEK 1

ADDITION

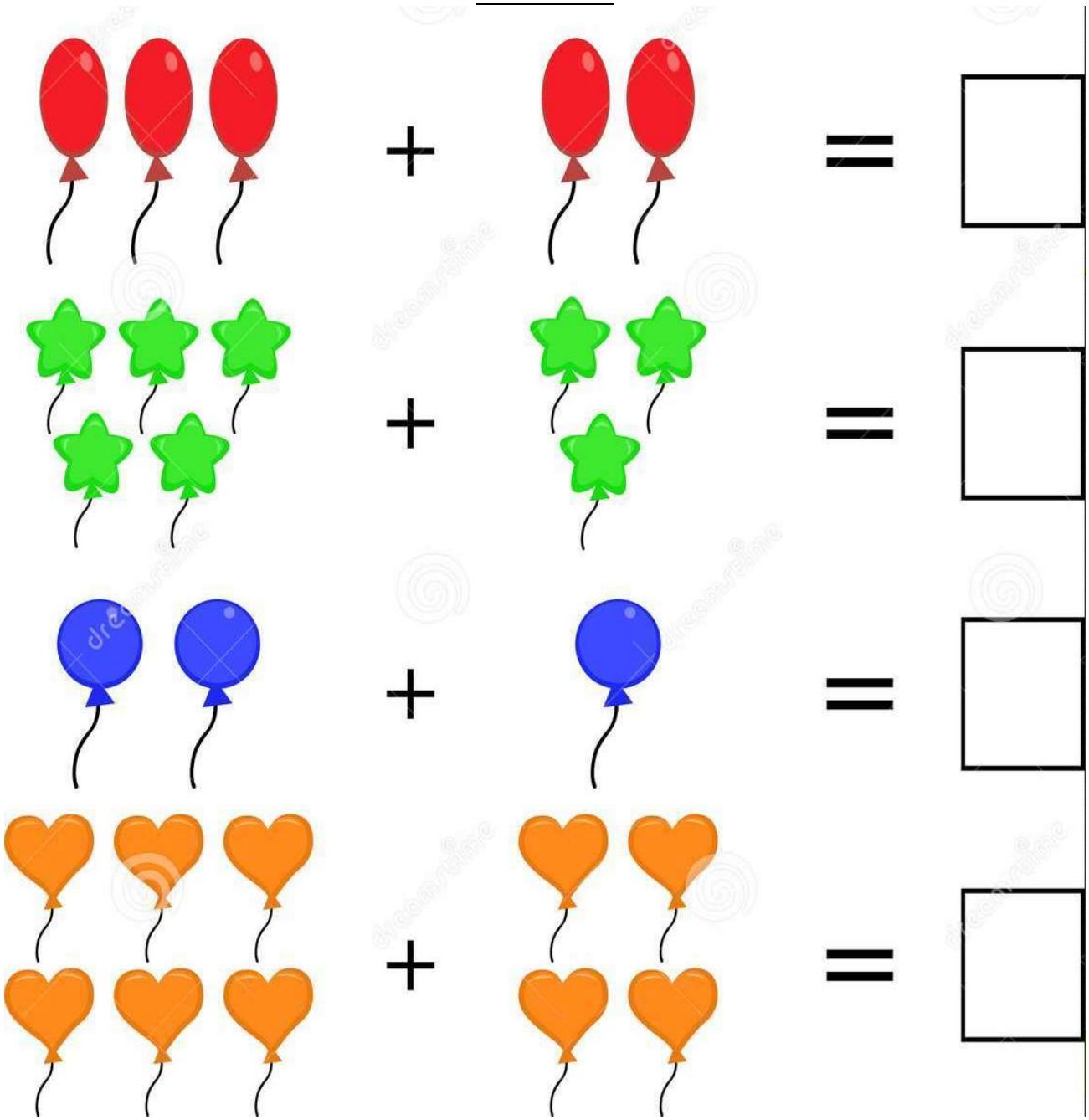

Army Public School
Preschool sector G-DHA II
Islamabad

Class:Prep

WEEK 2

Trace the word:

zero zero zero

Write the word:

Rainbow Write:

zero zero

Find the word:

zero	as	and	zero	me	I	the
see	in	but	can	zero	it	to
was	zero	an	at	like	but	and

Make the word:

e a z o r

Army Public School
Preschool sector G-DHA II
Islamabad

Class:Prep

WEEK 3

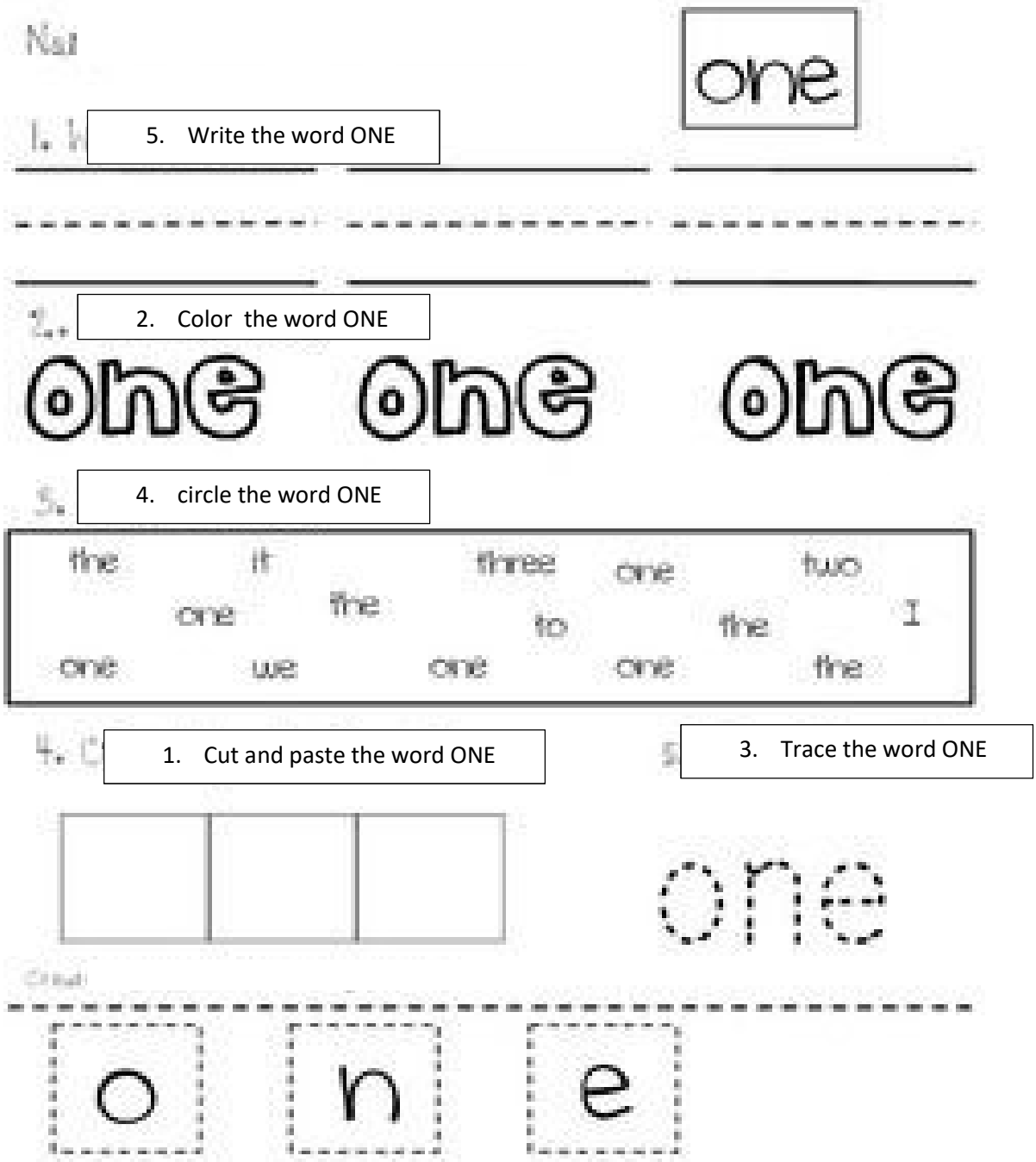

Army Public School
Preschool sector G-DHA II
Islamabad

Class:Prep

WEEK 2

More and Fewer

Color the box that has **more** stars.

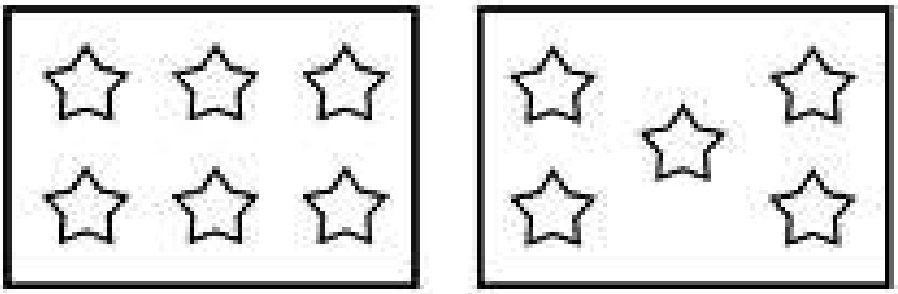

Color the box that has **fewer** hearts.

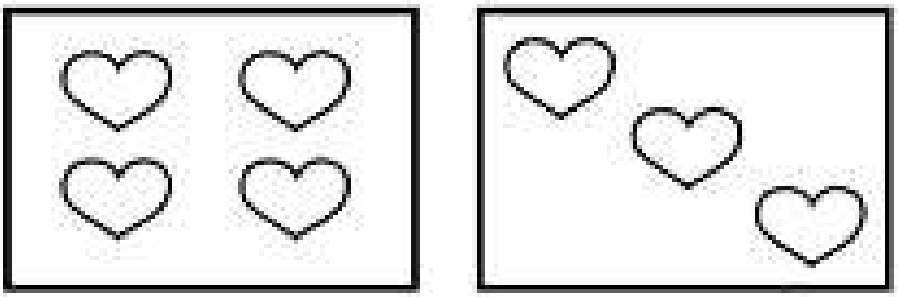

Color the box that has **more** smiles.

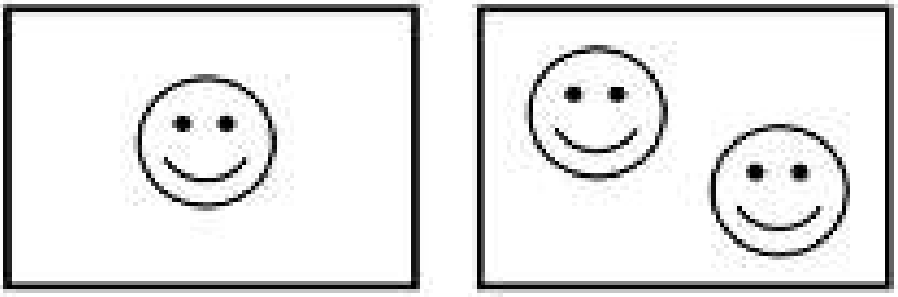

Color the box that has **fewer** diamonds.

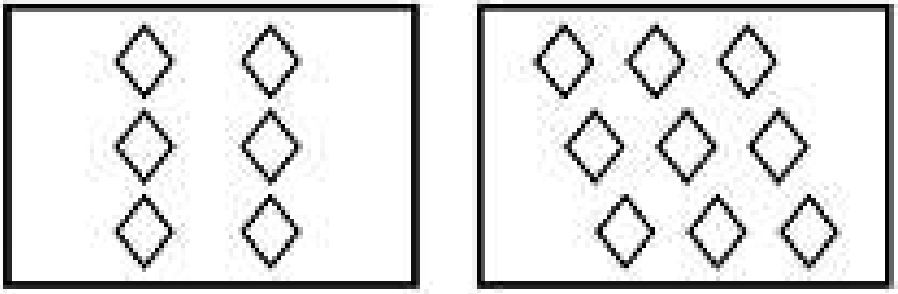

Army Public School
Preschool sector G-DHA II
Islamabad

Class:Prep

WEEK 2

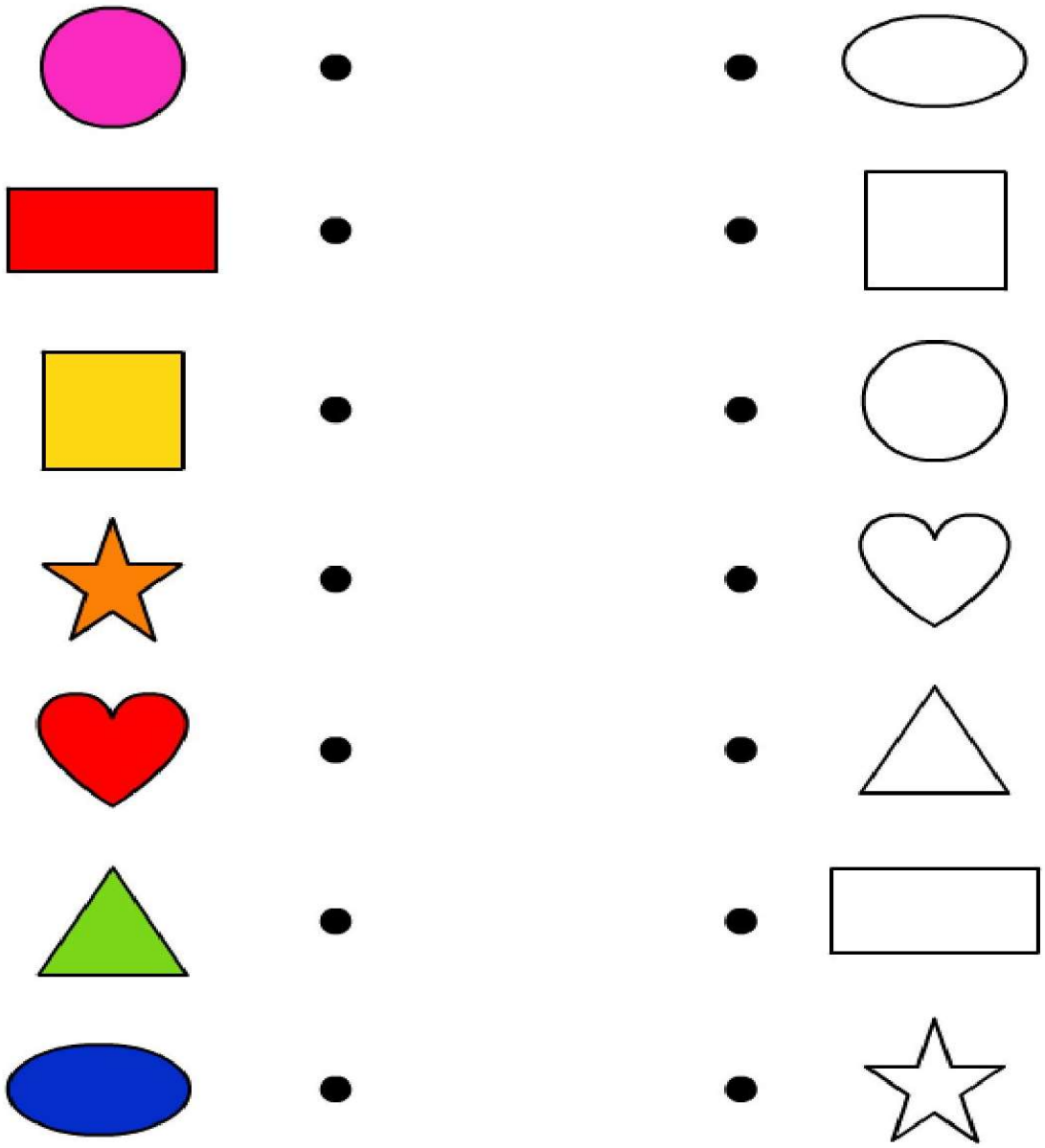

Draw a line from each shape on the left to the matching shape on the right side of the page.

Army Public School
Preschool sector G-DHA II
Islamabad

Class:Prep

WEEK 1

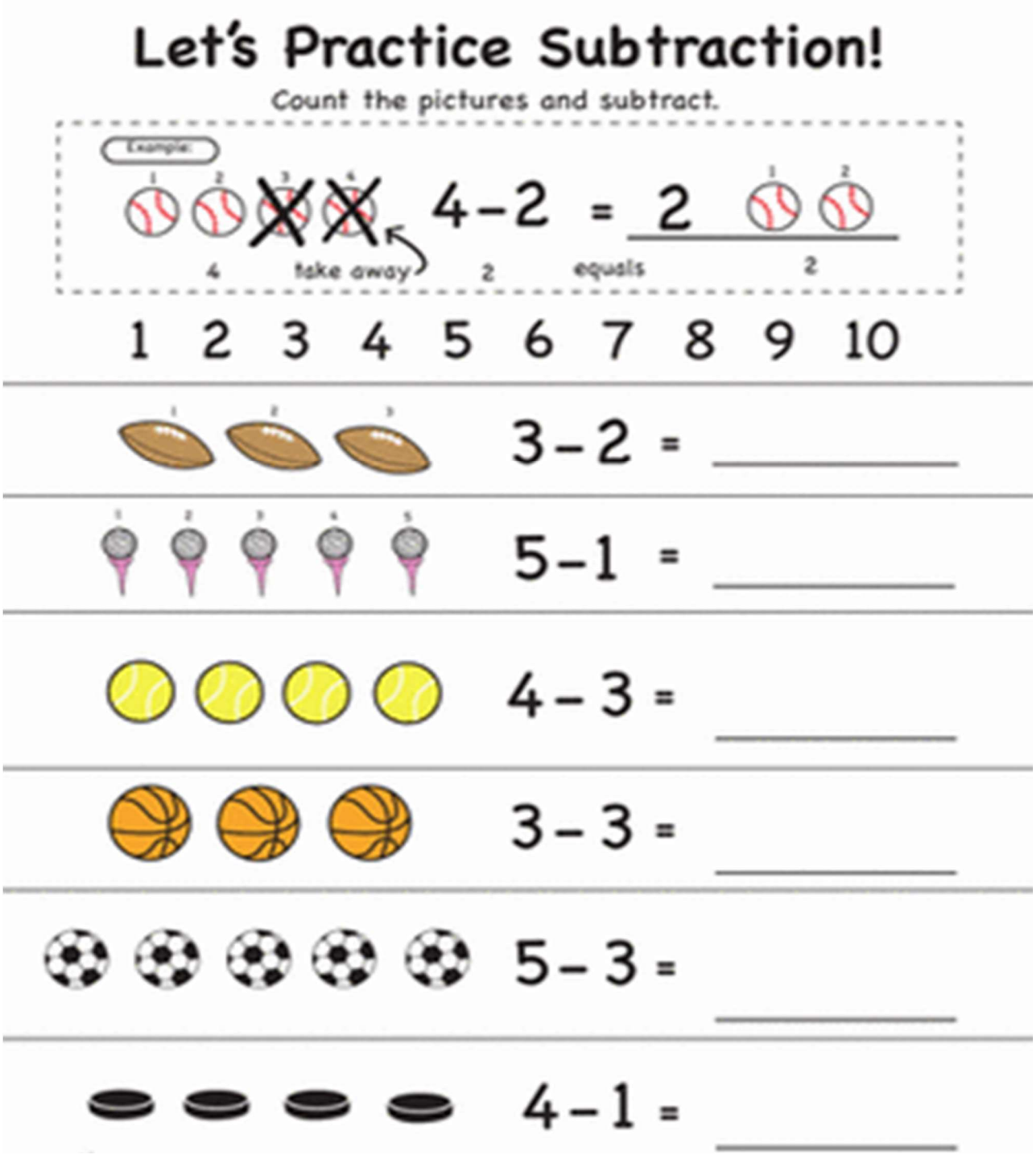

Army Public School
Preschool sector G-DHA II
Islamabad

Class:Prep

WEEK 1

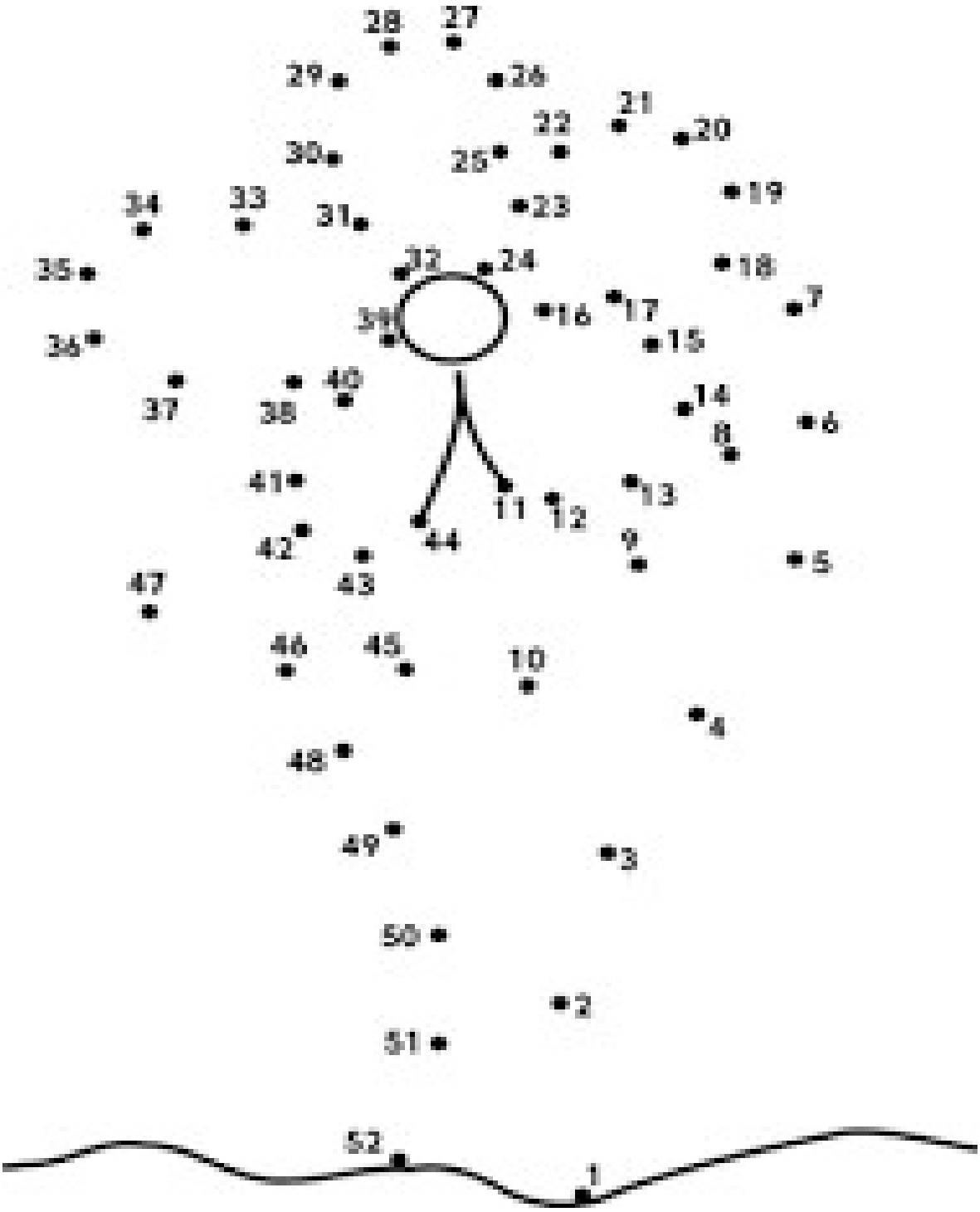

Join DOT to DOT, Guess and color the picture

Army Public School
Preschool sector G-DHA II
Islamabad

Class:Prep

WEEK 1

Write each missing number.

1		3		5			8
9		11		13			16
17		19		21			24
25		27		29			32
33		35		37			40
41		43		45			48
			49	50			

Army Public School
Preschool sector G-DHA II
Islamabad

Class:Prep

WEEK 1

Color the picture according to the key of the bottom.

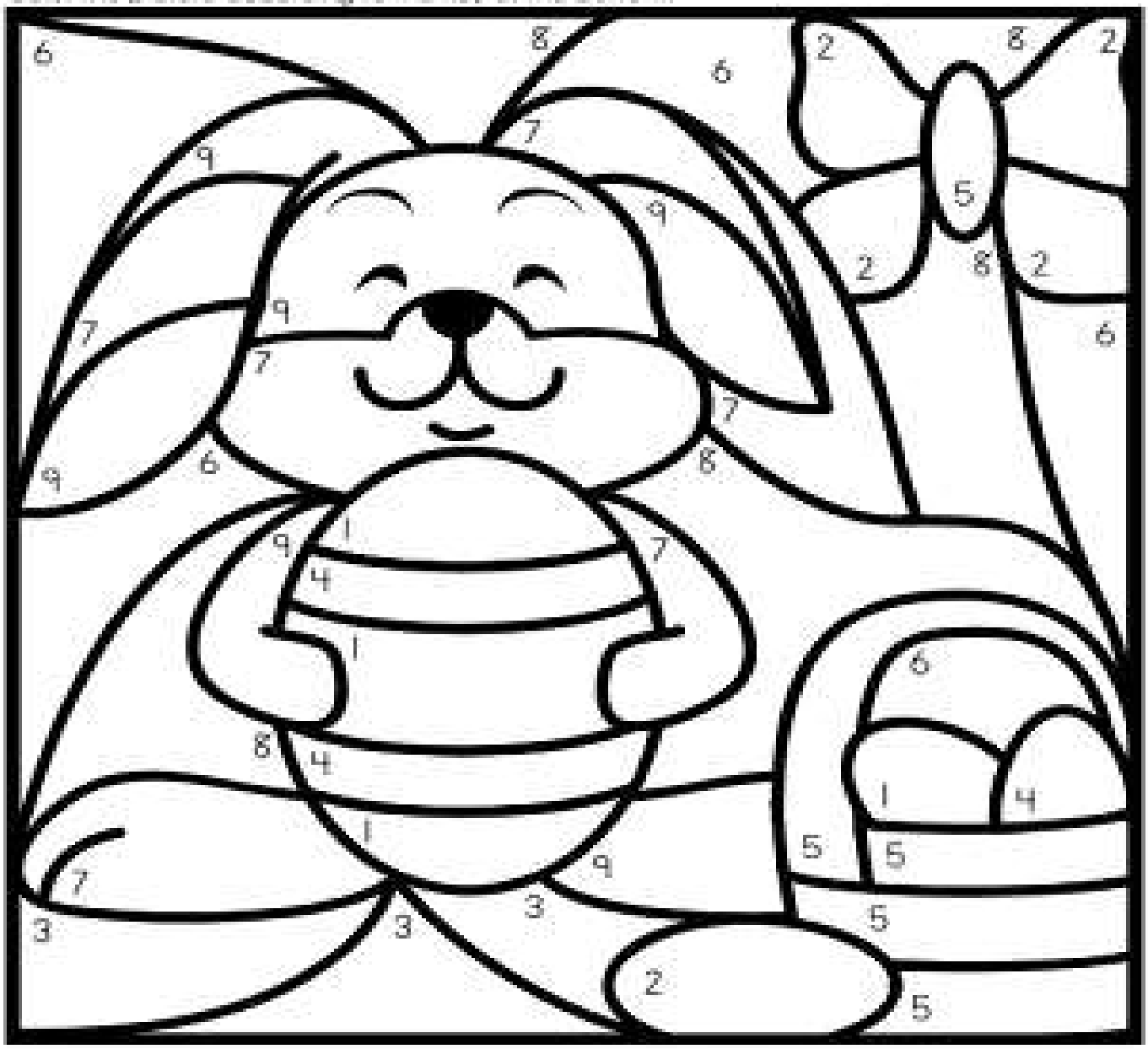

Brown	5	Green	3
Yellow	7, 9	Blue	6, 8
Red	2	Purple	1
Pink	4		

Army Public School
Preschool sector G-DHA II
Islamabad

Class:Prep

WEEK 1

WRITE THE NUMBER WORDS 50 – 54

50	51	52	53	54

Army Public School
Preschool sector G-DHA II
Islamabad

Class:Prep

WEEK 3

WRITE THE NUMBER WORDS 55 – 59

55		56		57		58		59

Army Public School
Preschool sector G-DHA II
Islamabad

Class:Prep

WEEK 3

Two by Two

Learn to identify the number two.

Trace the number two.

2 2 2 2 2 2 2

Can you write it by yourself?

Now trace the word two.

two two two two

Write it by yourself.

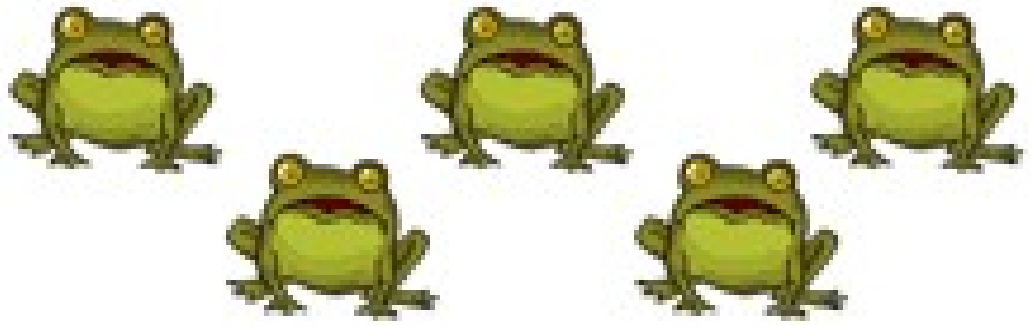

Circle two frogs.